

Microscope Practice

Name: _____



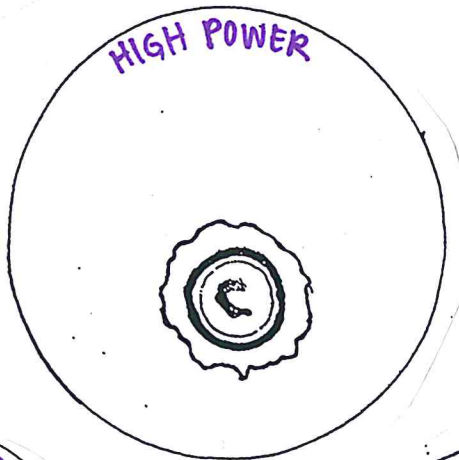

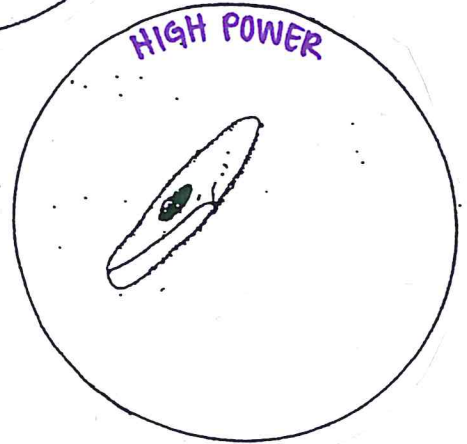

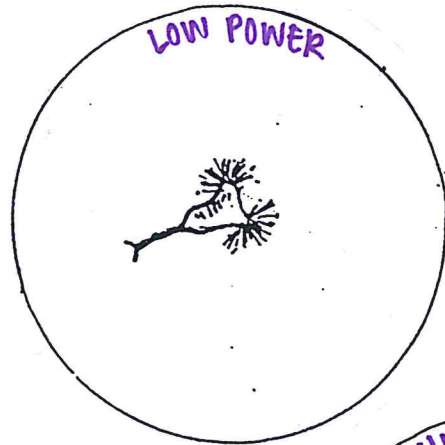

Assignment #: _____

Date: _____


Period: _____

Estimating Size of Specimens

*DIRECTIONS: Find the length of each specimen. Use your handout & box your answers with units.




*DIRECTIONS: view images provided. Accurately sketch & estimate specimen lengths. Complete with titles & labels for each example.




Name: _____

Magnification: _____ Size: _____




Name: _____

Magnification: _____ Size: _____



Name: _____

Magnification: _____ Size: _____



Name: _____

Magnification: _____ Size: _____